Toán Lớp 1

Kiêm tra bài cũ

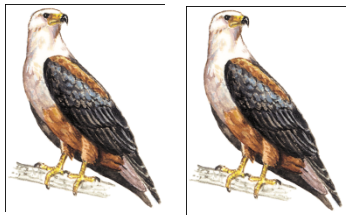

2 - 1 = 1

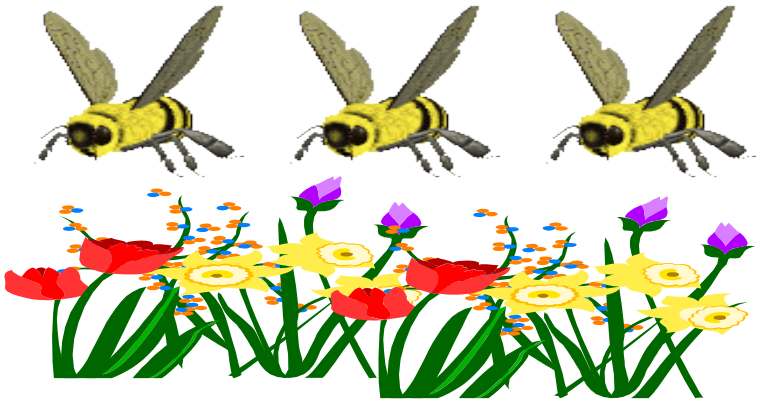

Hai trừ một bằng một

3 - 1 = 2

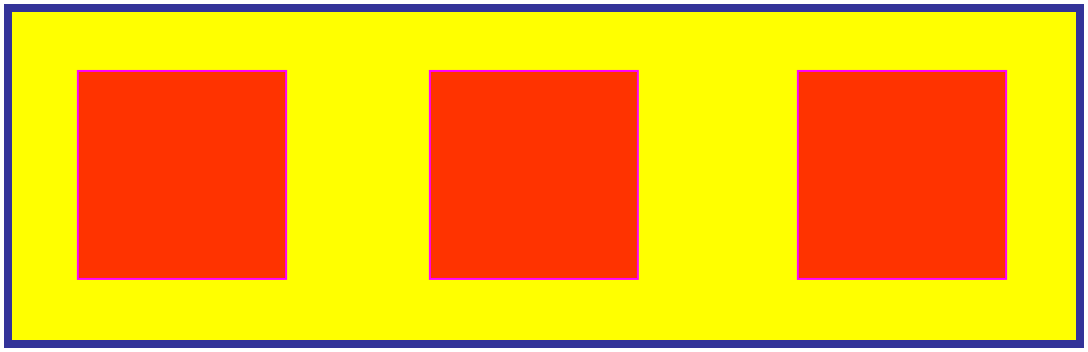

Ba trừ một bằng hai

3 - 2 = 1

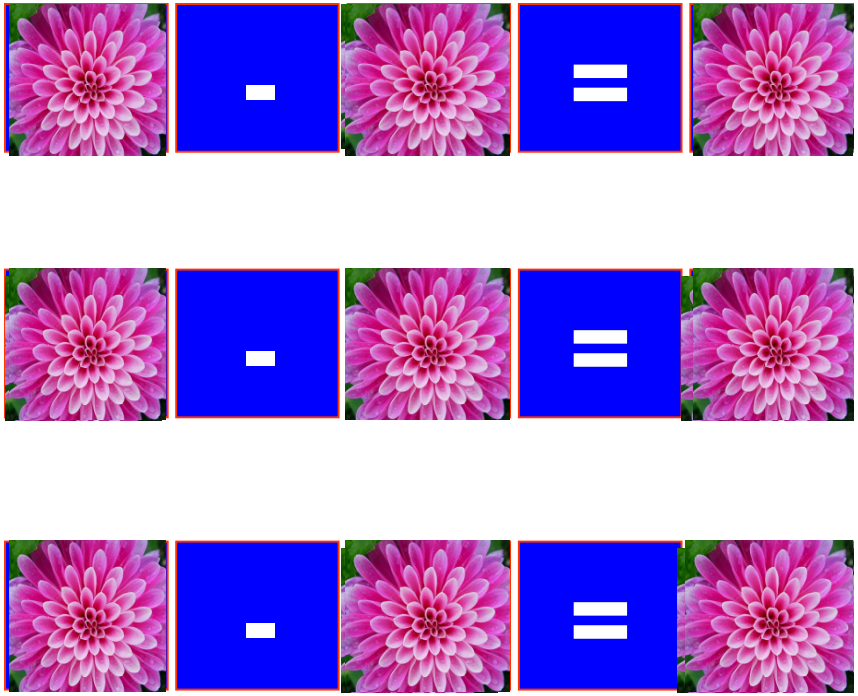

Ba trừ hai bằng một

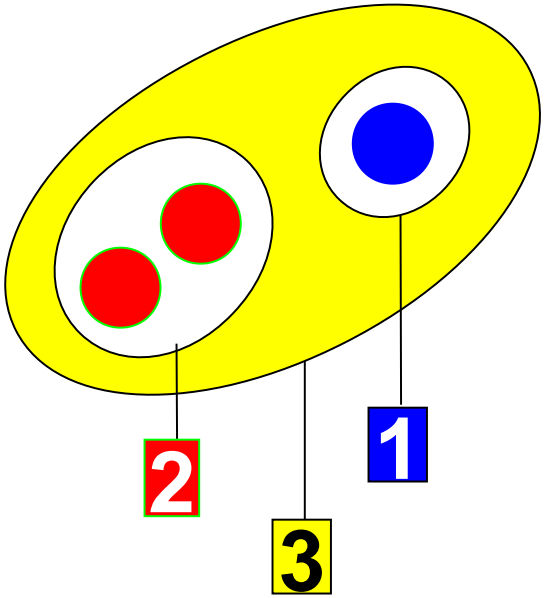
2
3
1

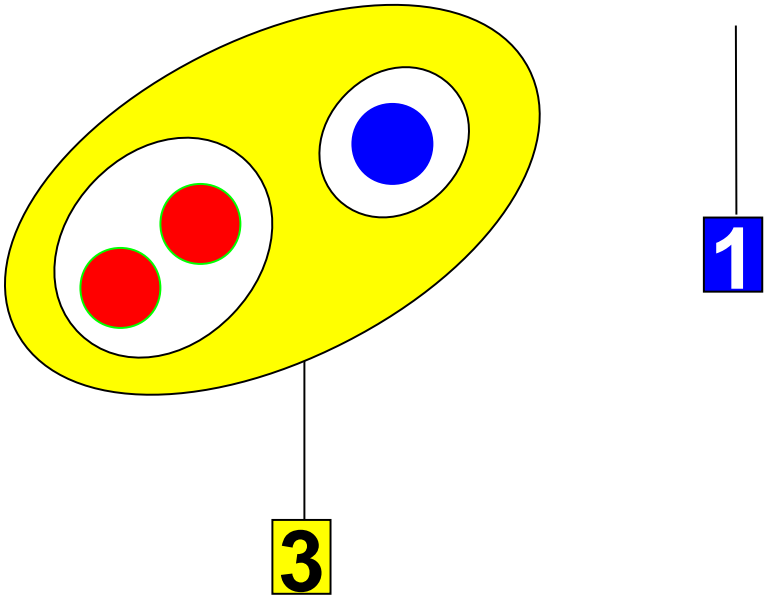
1
3

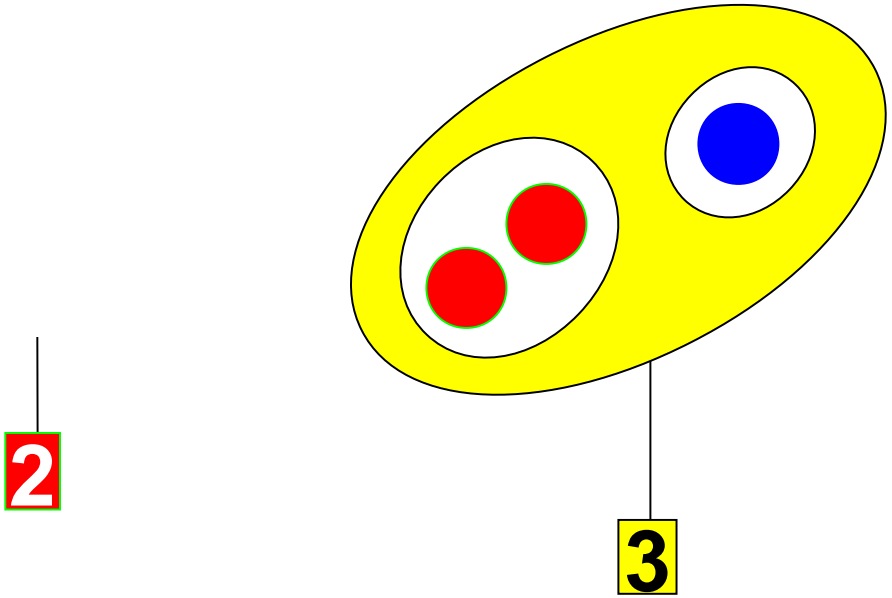
2
3

Thư giãn

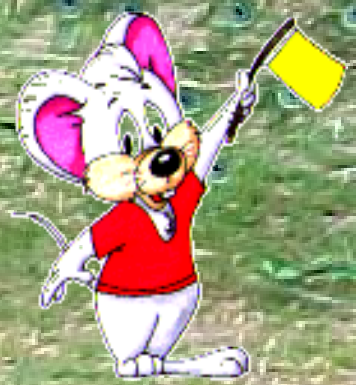

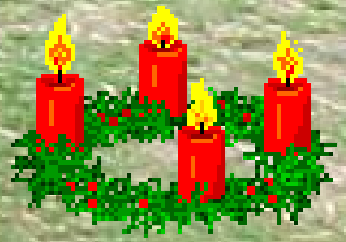

LUYỜN TỐP

Bài 1: Tính

2 – 1 = 1 3 - 1= 2 1 + 1= 2 1 + 2 =3

3 – 1 =2 3 - 2 = 1 2 - 1=1 3 - 2 =1

3 – 2 =1 2 - 1 = 1 3 - 1= 2 3 - 1 = 2

Bài 2: Tính

$$\begin{array}{r} 2 \\ -\ 1 \\ \hline 1 \end{array}$$

$$\begin{array}{r} 3 \\ -\ 1 \\ \hline 2 \end{array}$$

$$\begin{array}{r} 3 \\ -\ 2 \\ \hline 1 \end{array}$$

Bài 3:

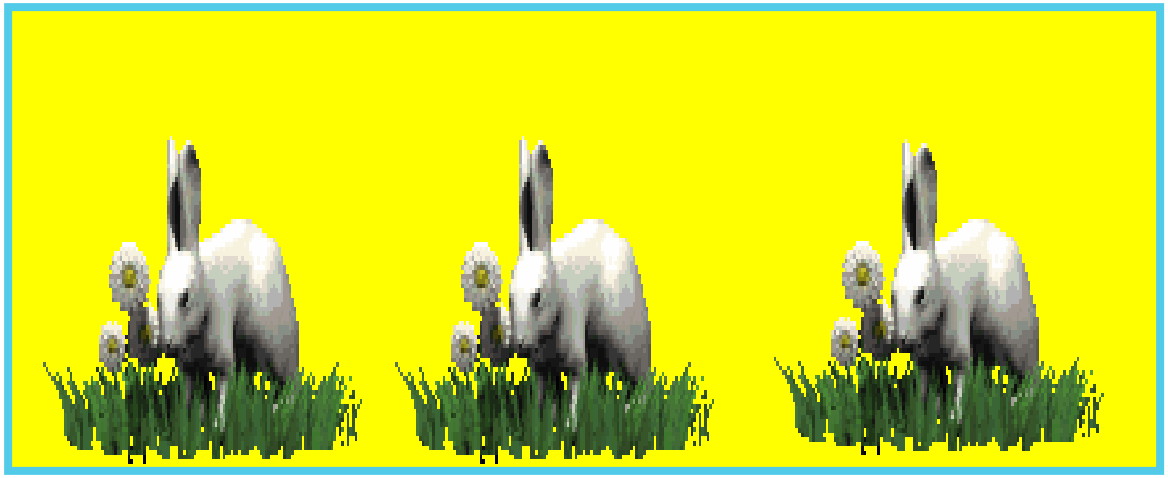

Viết phép tính thích hợp

3	–	2	=	1

Trò chơi: Tìm nhà cho Vật

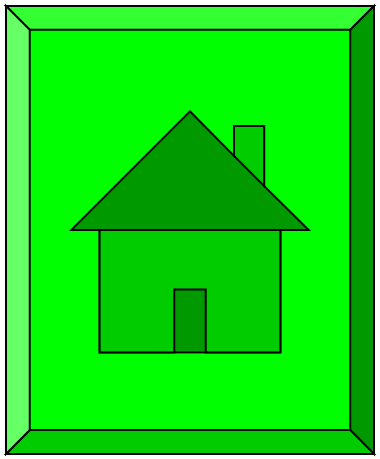

3-1-1

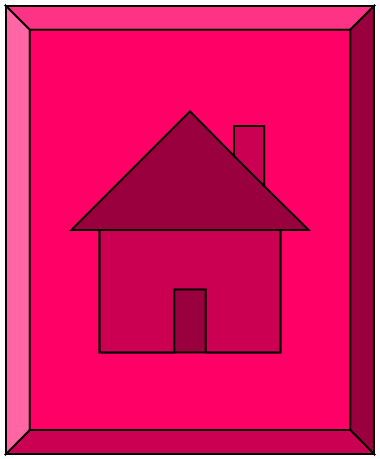

3-1+1

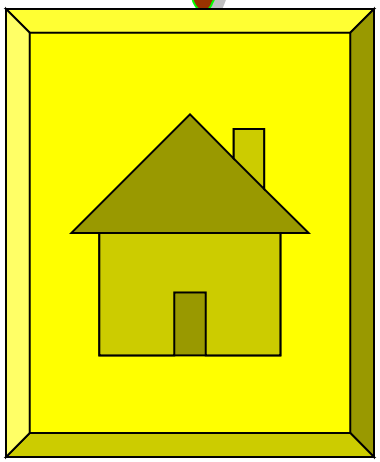

2+3

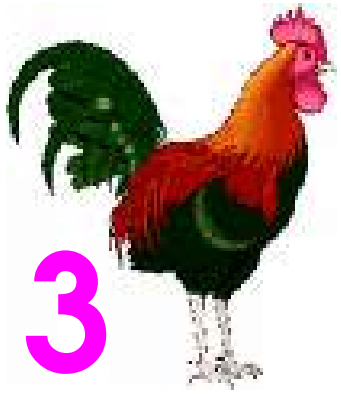

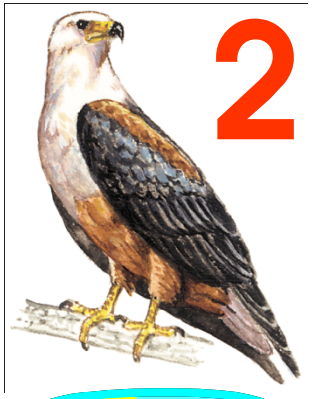

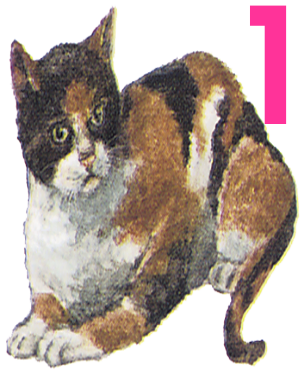

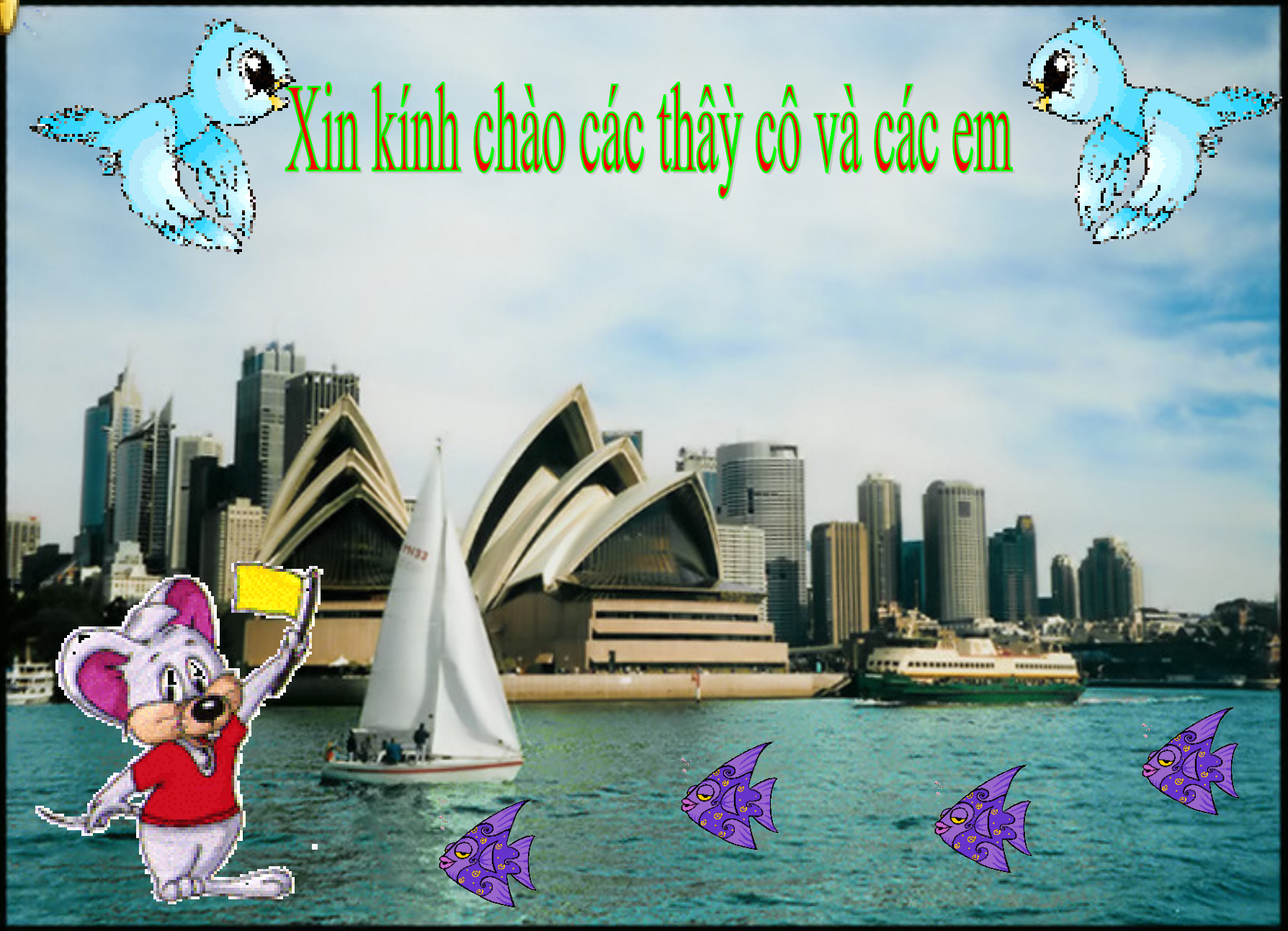
Xin kính chào các thầy cô và các em